Combined Higher Secondary Level (10+2) Examination-2018

Roll No.	9C . 3
Registration No.	91 2
Name	SH
Test Venue	iON Digital Zone iDZ Akshay Colony
Test Time	10:00 AM - 11:00 AM
Test Date	03/07/2019

Section General Intelligence

Q.1 Select the word-pair in which the two words are related in the same way as are the two words in the following word-pair.

Year : June

Ans
✗ 1. April : Month
✓ 2. Week : Thursday
✗ 3. Year : Century
✗ 4. Week : Calendar

Question ID : **98958015766**
Status : **Answered**
Chosen Option : **3**

Q.2 Three of the following four words are alike in a certain way and one is different. Pick the odd word out.

Ans
✓ 1. Driving
✗ 2. Surfing
✗ 3. Swimming
✗ 4. Parasailing

Question ID : **98958015768**
Status : **Answered**
Chosen Option : **2**

Q.3 Select the set in which the numbers are related in the same way as are the numbers of the following set.

(11, 13, 288)

Ans
✗ 1. (3, 5, 31)
✓ 2. (7, 11, 162)
✗ 3. (19, 23, 828)
✗ 4. (13, 17, 415)

Question ID : **98958015774**
Status : **Answered**
Chosen Option : **1**

Q.4 Painter' is related to 'Paintbrush' in the same way as 'Farmer' is related to '_____'.

Ans
✓ 1. Plough

www.shikarat.com

✗ 2. Crops

✗ 3. Colour

✗ 4. Harvest

Question ID : **98958015763**
Status : **Answered**
Chosen Option : **2**

Q.5 **Select the option that is related to the third letter-cluster in the same way as the second letter-cluster is related to the first letter-cluster.**

MARK : FHMP :: LOAN : _____

Ans

✗ 1. SVVE

✓ 2. EVVS

✗ 3. EVSV

✗ 4. SVEV

Question ID : **98958015762**
Status : **Not Answered**
Chosen Option : **--**

Q.6

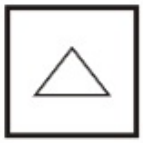

Select the option in which the given figure is embedded.

Ans

✓ 1. 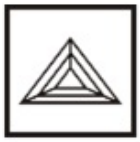

✗ 2. 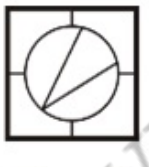

✗ 3. 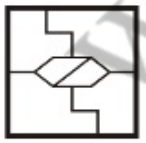

✗ 4. 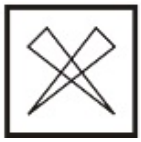

Question ID : **98958015780**
Status : **Not Answered**
Chosen Option : **--**

Q.7

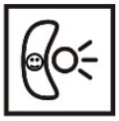

www.shikarat.com

Select the correct mirror image of the given figure when the mirror is placed to the right of the figure.

Ans

✗ 1. 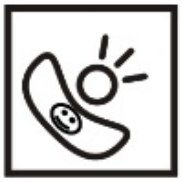

✓ 2. 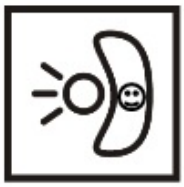

✗ 3. 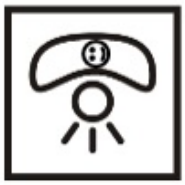

✗ 4. 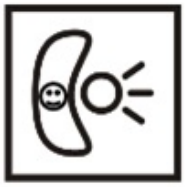

Question ID : **98958015782**
Status : **Answered**
Chosen Option : **2**

Q.8 If FINGER is coded as 15232112239 and MARKET is coded as 14192916252, then how will MILTON be coded as?

Ans

✗ 1. 21223239525

✓ 2. 22213235295

✗ 3. 2222213355

✗ 4. 22122353295

Question ID : **98958015761**
Status : **Not Answered**
Chosen Option : **--**

Q.9 Select the option that is related to the third number in the same way as the second number is related to the first number.

68 : 100 :: 45 : _____

Ans

✓ 1. 41

✗ 2. 114

✗ 3. 141

✗ 4. 14

www.shikarat.com

Question ID : **98958015772**
Status : **Answered**
Chosen Option : **3**

Q.10 Select the set in which the numbers are related in the same way as are the numbers of the following set.

(11, 13, 17)

Ans

✔ 1. (19, 23, 29)

✘ 2. (5, 7, 9)

✘ 3. (29, 31, 41)

✘ 4. (31, 37, 43)

Question ID : **98958015773**
Status : **Not Answered**
Chosen Option : **--**

Q.11 Three of the following four letter-clusters are alike in a certain way and one is different. Pick the odd one out.

Ans

✔ 1. OKL

✘ 2. EZV

✘ 3. UPF

✘ 4. AVZ

Question ID : **98958015767**
Status : **Answered**
Chosen Option : **4**

Q.12 Select the Venn diagram that best illustrates the relationship between the following classes.

Lecturers, Singers, Men

Ans

✔ 1. 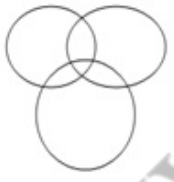

✘ 2. 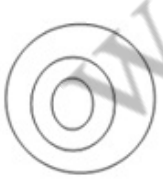

✘ 3. 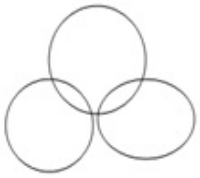

✘ 4. 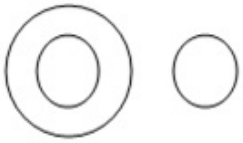

www.shikarat.com

Question ID : **98958015783**
Status : **Answered**
Chosen Option : **3**

Q.13 Three statements are given, followed by three conclusions numbered I, II and III. Assuming the statements to be true, even if they seem to be at variance with commonly known facts, decide which of the conclusions logically follow(s) from the statements.

Statements:
Some tractors are boats.
All cups are boats.
All jars are tractors.

Conclusions:
I. Some tractors are cups.
II. No jar is boat.
III. Some cups are jars.

Ans
✗ 1. Only conclusions II and III follow.
✗ 2. Only conclusions I and II follow.
✓ 3. None of the conclusions follows.
✗ 4. Only conclusions I and III follow.

Question ID : **98958015769**
Status : **Answered**
Chosen Option : **2**

Q.14 There are two Married couples in a family. % has two children. A is wife of @, who is brother of #. F is daughter of %. U is sister of S, who is son of @. T is son of #, who is a male.

How is A is related to %?

Ans
✗ 1. Brother in law
✗ 2. Brother
✗ 3. Sister
✓ 4. Sister in law

Question ID : **98958015765**
Status : **Not Answered**
Chosen Option : **--**

Q.15 Which two signs should be interchanged in the following equation to make it correct?

28 - 42 ÷ 2 + 276 × 23 = -44

Ans
✗ 1. + and ÷
✗ 2. × and +
✓ 3. × and ÷
✗ 4. + and -

Question ID : **98958015771**
Status : **Answered**
Chosen Option : **1**

Q.16 Which number will replace the question mark (?) in the following series?

3, 14, 29, 38, 51, 58, 69, ?

Ans
✓ 1. 74
✗ 2. 47

www.shikarat.com

3. 73

4. 37

Question ID : **98958015775**
Status : **Answered**
Chosen Option : **1**

Q.17 Arrange the following words in the order as they would appear in English dictionary.

1. Denote
2. Destiny
3. Diagonal
4. Demand
5. Density

Ans

1. 4, 1, 5, 2, 3

2. 4, 3, 2, 1, 5

3. 3, 5, 1, 4, 2

4. 4, 1, 2, 5, 3

Question ID : **98958015759**
Status : **Answered**
Chosen Option : **2**

Q.18 Select the combination of letters that when sequentially placed in the gaps of the given letter series will complete the series.

a_b_aad_ca_dbc_adb_a

Ans

1. dcbaac

2. dbcaca

3. dcabac

4. dcabca

Question ID : **98958015764**
Status : **Not Answered**
Chosen Option : **--**

Q.19 In a code language, LOGITECH is written as CFCEBAYD. How will INFORMATION be written as in that language?

Ans

1. EEBFIDWBEFE

2. EBEFDIWBEFE

3. EBEDIFBWFEE

4. EEBFIDBWFEE

Question ID : **98958015760**
Status : **Not Answered**
Chosen Option : **--**

Q.20 Twenty teams take part in a football tournament. Each team has to play every other team. How many games would be played in the tournament?

Ans

1. 170

2. 195

3. 190

www.shikarat.com

✗ 4. 180

Question ID : **98958015770**
Status : **Not Answered**
Chosen Option : **--**

Q.21

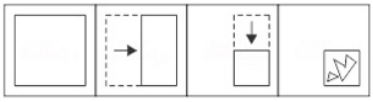

A paper is folded and cut as shown in the following figures. How will it appear when unfolded?

Ans

✗ 1. 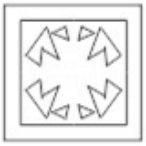

✗ 2. 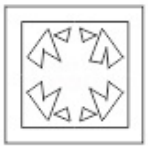

✗ 3. 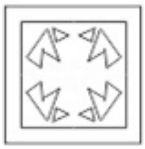

✓ 4. 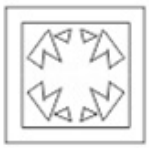

Question ID : **98958015781**
Status : **Not Answered**
Chosen Option : **--**

Q.22

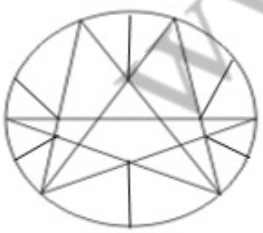

How many triangles are present in the following figure?

Ans

✗ 1. 30

✓ 2. 28

✗ 3. 24

✗ 4. 26

Question ID : **98958015779**
Status : **Not Answered**
Chosen Option : **--**

www.shikarat.com

Q.23

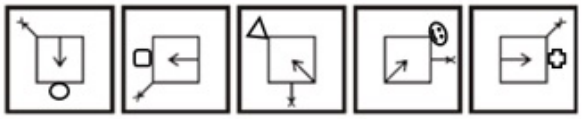

Select the figure that will come next in the following figure series.

Ans

✗ 1. 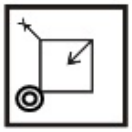

✓ 2. 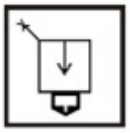

✗ 3. 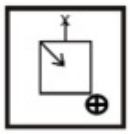

✗ 4. 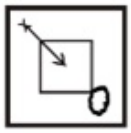

Question ID : **98958015778**
Status : **Not Answered**
Chosen Option : **--**

Q.24 Three of the following four numbers are alike in a certain way and one is different. Pick the number that is different from the rest.

Ans

✓ 1. 7261

✗ 2. 2421

✗ 3. 5472

✗ 4. 4842

Question ID : **98958015776**
Status : **Not Answered**
Chosen Option : **--**

Q.25

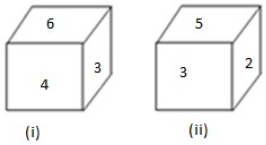

Two different positions of the same dice are shown. Which number will be at the top if 2 is at the bottom?

Ans

✓ 1. 6

✗ 2. 1

✗ 3. 3

✗ 4. 4

Question ID : **98958015777**

www.shikarat.com

Status : **Not Answered**
Chosen Option : **--**

Section : **General Awareness**

Q.1 Who among the following has been appointed as the Ethics Officer of the Indian cricket board in March 2019?

Ans
✔ 1. D.K.Jain
✘ 2. Suresh Babu
✘ 3. Dinesh Kumar Verma
✘ 4. Milind Kharat

Question ID : **98958015129**
Status : **Answered**
Chosen Option : **4**

Q.2 In which year was the Central Board of Revenue Act in India promulgated?

Ans
✘ 1. 1953
✔ 2. 1963
✘ 3. 1983
✘ 4. 1973

Question ID : **98958015117**
Status : **Answered**
Chosen Option : **4**

Q.3 Who is the Asian cricketer named as the first non-British president of the prestigious Marylebone Cricket Club (MCC)?

Ans
✔ 1. Kumar Sangakkara
✘ 2. Wasim Akram
✘ 3. Mahela Jayawardene
✘ 4. Sunil Gavaskar

Question ID : **98958015134**
Status : **Answered**
Chosen Option : **3**

Q.4 Which of the following is NOT one of the tools of Robotics Process Automation?

Ans
✘ 1. Ui Path
✔ 2. PowerCenter
✘ 3. Blue Prism
✘ 4. Automation Anywhere

Question ID : **98958015122**
Status : **Answered**
Chosen Option : **1**

Q.5 Indira Sagar Dam which is a concrete gravity dam is located in which of the following states of India?

Ans
✘ 1. Uttar Pradesh

www.shikarat.com

✗ 2. Maharashtra

✗ 3. Chattisgarh

✓ 4. Madhya Pradesh

Question ID : **98958015125**
Status : **Answered**
Chosen Option : **1**

Q.6 The distributory of which river takes the name 'Padma' in Bangladesh?

Ans

✗ 1. Brahmaputra

✗ 2. Jhelum

✓ 3. Ganga

✗ 4. Indus

Question ID : **98958015126**
Status : **Answered**
Chosen Option : **3**

Q.7 Which of the following banks was founded by Muttaiya Chidambaram Chettiar Muthiah Chidambaram Chettiar in Chennai in 1937?

Ans

✗ 1. Dhanlaxmi Bank

✗ 2. Syndicate Bank

✗ 3. Canara Bank

✓ 4. Indian Overseas Bank

Question ID : **98958015130**
Status : **Answered**
Chosen Option : **2**

Q.8 Which committee was appointed to give a detailed report on the Non Performing Assets of public sector banks?

Ans

✗ 1. Malegam Committee

✗ 2. Mandal Committee

✗ 3. Srikrishna Committee

✓ 4. Pannir Selvam Committee

Question ID : **98958015132**
Status : **Answered**
Chosen Option : **4**

Q.9 Reliance Infrastructure has bagged a Rs 648 crore contract from the Airport Authority of India to build a new airport at which of the following locations of Gujarat?

Ans

✓ 1. Hirasar

✗ 2. Veraval

✗ 3. Keshod

✗ 4. Ambaji

Question ID : **98958015116**
Status : **Answered**
Chosen Option : **2**

www.shikarat.com

Q.10 Which popular Indian band of the 90s released their first album 'Boondein' with Mohit Chauhan as the lead?

Ans
- ✗ 1. Lost Stories
- ✗ 2. 13AD
- ✓ 3. Silk Route
- ✗ 4. Pentagram

Question ID : **98958015115**
Status : **Answered**
Chosen Option : **1**

Q.11 In April 2018, the United Nations General Assembly declared 3rd June as _____.

Ans
- ✗ 1. World Motorcycle Day
- ✓ 2. World Bicycle Day
- ✗ 3. World Water Transport Day
- ✗ 4. World Automobile Day

Question ID : **98958015137**
Status : **Answered**
Chosen Option : **3**

Q.12 When pressure is applied to a fluid, the pressure change is transmitted to every part of the fluid without any loss. Which of the following laws explains this phenomenon?

Ans
- ✓ 1. Pascal's Law
- ✗ 2. Avogadro's Law
- ✗ 3. Bernoulli's Law
- ✗ 4. Hooke's Law

Question ID : **98958015120**
Status : **Answered**
Chosen Option : **1**

Q.13 In the new 2019 Narendra Modi cabinet, which portfolio is assigned to Smriti Irani?

Ans
- ✓ 1. Ministry of Women and Child Development
- ✗ 2. Ministry of External Affairs
- ✗ 3. Ministry of Human Resource Development
- ✗ 4. Ministry of Law and Justice

Question ID : **98958015136**
Status : **Answered**
Chosen Option : **1**

Q.14 In which year the Indian cricket team won the ODI World Cup for men for the second time?

Ans
- ✗ 1. 2007
- ✗ 2. 2003
- ✗ 3. 2015
- ✓ 4. 2011

www.shikarat.com

Question ID : **98958015133**
Status : **Answered**
Chosen Option : **4**

Q.15 The world body governing of which sport has introduced a new game format called "Triples"?

Ans
✗ 1. Squash
✗ 2. Tennis
✓ 3. Badminton
✗ 4. Table tennis

Question ID : **98958015135**
Status : **Answered**
Chosen Option : **1**

Q.16 In which year was the State Financial Corporation Act passed? The Act provides for the establishment of state financial corporations.

Ans
✗ 1. 1983
✗ 2. 1972
✓ 3. 1951
✗ 4. 1947

Question ID : **98958015131**
Status : **Answered**
Chosen Option : **2**

Q.17 In the context of Cloud Computing, what is the full form of PaaS?

Ans
✗ 1. Performance as a Service
✗ 2. Protocol as a Service
✗ 3. Payment as a Service
✓ 4. Platform as a Service

Question ID : **98958015121**
Status : **Answered**
Chosen Option : **1**

Q.18 Pandit Shivkumar Sharma, who is a recipient of Padma Vibhushan, is associated with which of the following instruments?

Ans
✓ 1. Santoor
✗ 2. Tabla
✗ 3. Flute
✗ 4. Viloin

Question ID : **98958015114**
Status : **Answered**
Chosen Option : **1**

Q.19 The Valley of Flowers National Park is located in _____.

Ans
✗ 1. Meghalaya
✗ 2. Jammu & Kashmir

www.shikarat.com

✗ 3. Himachal Pradesh

✓ 4. Uttarakhand

Question ID : **98958015124**
Status : **Answered**
Chosen Option : **3**

Q.20 In January 2019, which panel was setup by the RBI to suggest measures to strengthen the safety of the digital payments ecosystem in India?

Ans

✗ 1. Sudha Murthy Panel

✗ 2. Urjit Patel Panel

✓ 3. Nandan Nilekani Panel

✗ 4. Raghuram Rajan Panel

Question ID : **98958015138**
Status : **Answered**
Chosen Option : **4**

Q.21 For which specific reason is Pingali Venkayya remembered even today?

Ans

✓ 1. He designed the Indian National Flag

✗ 2. He helped in the annexation of Hyderabad

✗ 3. He helped in the annexation of Goa

✗ 4. He composed the music for the National Anthem

Question ID : **98958015127**
Status : **Answered**
Chosen Option : **4**

Q.22 The quote "Bombs and pistols do not make a revolution. The sword of revolution is sharpened on the whetting-stone of ideas" belongs to which of the following freedom fighters?

Ans

✓ 1. Bhagat Singh

✗ 2. Bal Gangadhar Tilak

✗ 3. Lala Lajpat Rai

✗ 4. Subhash Chandra Bose

Question ID : **98958015128**
Status : **Answered**
Chosen Option : **2**

Q.23 The terms systolic and diastolic are used in the context of_____

Ans

✗ 1. Detecting problems in eye sight

✗ 2. Finding blood vessels

✗ 3. Counting blood platelets

✓ 4. Measuring blood pressure

Question ID : **98958015118**
Status : **Answered**
Chosen Option : **4**

www.shikarat.com

Q.24 In which state is Sasthamcotta Lake located?

Ans

✔ 1. Kerala

✘ 2. Karnataka

✘ 3. Telangana

✘ 4. Tamil Nadu

Question ID : **98958015123**
Status : **Answered**
Chosen Option : **1**

Q.25 Dolomite is an ore of which of the following metals?

Ans

✘ 1. Potassium

✔ 2. Calcium

✘ 3. Strontium

✘ 4. Aluminium

Question ID : **98958015119**
Status : **Answered**
Chosen Option : **3**

Section : **Quantitative Aptitude**

Q.1

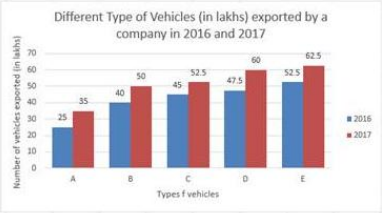

The given Bar Graph presents Different Type of Vehicles (in lakhs) exported by a company in 2016 and 2017.

The total number of vehicles of type C and E exported by the company in 2017 is what percentage (correct to one decimal place) more than the total number of vehicles of type A, B and C exported in 2016?

Ans

✘ 1. 4.1

✔ 2. 4.5

✘ 3. 5.4

✘ 4. 5.2

Question ID : **98958015659**
Status : **Not Answered**
Chosen Option : **--**

Q.2

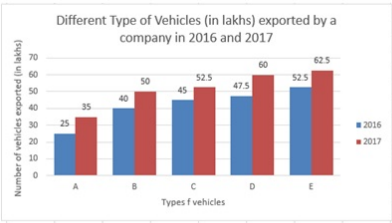

The given Bar Graph presents Different Type of Vehicles (in lakhs) exported by a company in 2016 and 2017.

What is the ratio of the total number of vehicles of type D and E exported by the company in 2016 to that of vehicles of type C and E exported in 2017?

www.shikarat.com

Ans
✔ 1. 20 : 23
✘ 2. 5 : 6
✘ 3. 10 : 11
✘ 4. 4 : 5

Question ID : **98958015656**
Status : **Not Answered**
Chosen Option : **--**

Q.3 An article is marked at a price which is 1.2 times its cost price. After allowing a certain discount on the marked price, the profit reduces to 10%. The discount percent is:

Ans
✘ 1. 10
✘ 2. $8\frac{2}{3}$
✘ 3. 9
✔ 4. $8\frac{1}{3}$

Question ID : **98958015639**
Status : **Not Answered**
Chosen Option : **--**

Q.4 If $\frac{(sin\theta - cosec\theta)(cos\theta - sec\theta)}{tan^2\theta - sin^2\theta} = r^3$, then $r =$

Ans
✔ 1. $\cot\theta$
✘ 2. $\tan\theta$
✘ 3. $\text{cosec}\,\theta \sec\theta$
✘ 4. $\sin\theta\cos\theta$

Question ID : **98958015654**
Status : **Not Answered**
Chosen Option : **--**

Q.5 O is the centre of a circle to which PAX and PBY are tangents from a point P at points A and B. Q is a point on the circle, such that $\angle QAX = 49°$ and $\angle QBY = 62°$. What is the measure of $\angle AQB$?

Ans
✘ 1. 63°
✘ 2. 59°
✘ 3. 67°
✔ 4. 69°

Question ID : **98958015650**
Status : **Not Answered**
Chosen Option : **--**

Q.6 A sum of ₹10000 amounts to ₹11664 in 2 years, at a certain rate percent per annum, when the interest is compounded yearly. What will be the simple interest on the same sum for $5\frac{2}{5}$ years at the same rate?

Ans
✘ 1. ₹4040
✘ 2. ₹4160

www.shikarat.com

3. ₹3840

4. ₹4320

Question ID : **98958015643**
Status : **Not Answered**
Chosen Option : **--**

Q.7 If $\sin\theta \ \ sec^2\theta = \frac{2}{3}, 0° < \theta < 90°$, then the value of $(tan^2\theta + cos^2\theta)$ is:

Ans

1. $\frac{5}{4}$

2. $\frac{11}{12}$

3. $\frac{7}{6}$

4. $\frac{13}{12}$

Question ID : **98958015655**
Status : **Not Answered**
Chosen Option : **--**

Q.8 If an eleven-digit number 5y5888406x6 is divisible by 72, then what is the value of $(9x - 2y)$, for the least value of x?

Ans

1. 7

2. 3

3. 4

4. 5

Question ID : **98958015644**
Status : **Not Answered**
Chosen Option : **--**

Q.9 If $cot\theta = \sqrt{6}$, then the value of $\frac{cosec^2\theta + sec^2\theta}{cosec^2\theta - sec^2\theta}$ is:

Ans

1. $\frac{48}{35}$

2. $\frac{43}{36}$

3. $\frac{49}{36}$

4. $\frac{7}{5}$

Question ID : **98958015653**
Status : **Not Answered**
Chosen Option : **--**

www.shikarat.com

Q.10 A circle circumscribes a rectangle whose sides are in the ratio 4 : 3. If the perimeter of the rectangle is 56 cm, then what is the area (in cm^2) of the circle?

Ans

✗ 1. 90π

✗ 2. 70π

✓ 3. 100π

✗ 4. 96π

Question ID : **98958015637**
Status : **Not Answered**
Chosen Option : **--**

Q.11 PQRS is a cyclic quadrilateral. If $\angle P$ is four times $\angle R$ and $\angle S$ is three times $\angle Q$, then the sum of $\angle Q$ and $\angle R$ is:

Ans

✗ 1. $86°$

✗ 2. $73°$

✗ 3. $77°$

✓ 4. $81°$

Question ID : **98958015649**
Status : **Not Answered**
Chosen Option : **--**

Q.12 The simplified value of $3 \times 2 \div 3\ of\ 2 \times 3 \div \left(5 + 5 \times 5 \div 5\ of\ 5 - 5 \div 10\ of\ \frac{1}{5}\right)$ is:

Ans

✗ 1. $\frac{30}{59}$

✗ 2. $\frac{2}{3}$

✓ 3. $\frac{6}{7}$

✗ 4. $\frac{17}{5}$

Question ID : **98958015645**
Status : **Not Answered**
Chosen Option : **--**

Q.13 A 360 m long train running at a uniform speed, crosses a platform in 55 seconds and a man standing on the platform in 24 seconds. What is the length (in metre) of the platform?

Ans

✓ 1. 465

✗ 2. 410

✗ 3. 445

✗ 4. 480

Question ID : **98958015636**
Status : **Not Answered**
Chosen Option : **--**

Q.14

www.shikarat.com

If $x + y + z = 2$, $xy + yz + zx = -11$, then the value of $x^3 + y^3 + z^3 - 3xyz$ is:

Ans

✗ 1. 148

✗ 2. 152

✗ 3. 70

✓ 4. 74

Question ID : **98958015648**
Status : **Not Answered**
Chosen Option : **--**

Q.15 In ΔABC, D and E are the points on sides AC and AB, respectively such that $\angle ADE = \angle B$. If AE = 8 cm, CD = 3 cm, DE = 6 cm and BC = 9 cm, then AD is equal to:

Ans

✗ 1. 6 cm

✗ 2. 8 cm

✗ 3. 7.5 cm

✓ 4. 9 cm

Question ID : **98958015652**
Status : **Not Answered**
Chosen Option : **--**

Q.16

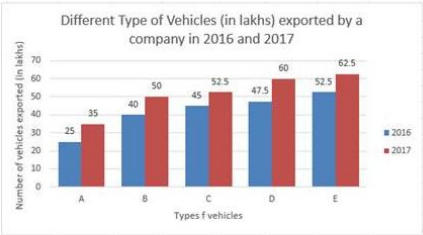

The given Bar Graph presents Different Type of Vehicles (in lakhs) exported by a company in 2016 and 2017.

The average number of all types of vehicles exported by the company in 2016 is what percent less than the number of type B vehicles exported in 2017?

Ans

✓ 1. 16

✗ 2. 18

✗ 3. 12

✗ 4. 15

Question ID : **98958015657**
Status : **Not Answered**
Chosen Option : **--**

Q.17 Sudha spends 80% of her income. When her income is increased by 30%, she increases her expenditure by 25%. Her savings are:

Ans

✓ 1. Increased by 50%

✗ 2. Decreased by 5%

✗ 3. Increased by 5%

✗ 4. Decreased by 30%

Question ID : **98958015640**

www.shikarat.com

Status : **Not Answered**
Chosen Option : **--**

Q.18 If x is real, and $x^4 - 5x^2 - 1 = 0$, then the value of $\left(x^6 - 3x^2 + \frac{3}{x^2} - \frac{1}{x^6} + 1\right)$ is:

Ans
✔ 1. 126
✘ 2. 96
✘ 3. 116
✘ 4. 110

Question ID : **98958015647**
Status : **Not Answered**
Chosen Option : **--**

Q.19 A vendor bought 40 dozen of fruits for ₹2400. Out of these, 30 fruits were rotten and thrown away. At what rate per dozen should he sell the remaining fruits to make a profit of 25%?

Ans
✔ 1. ₹80
✘ 2. ₹84
✘ 3. ₹90
✘ 4. ₹72

Question ID : **98958015641**
Status : **Not Answered**
Chosen Option : **--**

Q.20 If $24\sqrt{3}x^3 + 5\sqrt{5}y^3 = (2\sqrt{3}x + \sqrt{5}y) \times (Ax^2 + Bxy + Cy^2)$, then what is the value of $(A^2 - B^2 + C^2)$?

Ans
✔ 1. 109
✘ 2. 128
✘ 3. 108
✘ 4. 139

Question ID : **98958015646**
Status : **Not Answered**
Chosen Option : **--**

Q.21 Pipes A and B can fill a tank in 8 hours and 12 hours, respectively whereas pipe C can empty the full tank in 6 hours. A and B are opened for 3 hours and then closed and C is opened instantly. C will empty the tank in:

Ans
✔ 1. $3\frac{3}{4}$ hours
✘ 2. $4\frac{1}{4}$ hours
✘ 3. $4\frac{1}{2}$ hours
✘ 4. $3\frac{1}{2}$ hours

Question ID : **98958015635**
Status : **Not Answered**
Chosen Option : **--**

www.shikarat.com

Q.22 Eight years ago, the ratio of ages of A and B was 9 : 10. The ratio of their ages 4 years from now will be 12 : 13. What is the age (in years) of C now, if his age is 6 years more than that of A?

Ans
1. 48 ✗
2. 42 ✗
3. 50 ✓
4. 56 ✗

Question ID : **98958015642**
Status : **Not Answered**
Chosen Option : **--**

Q.23 The average weight of the students in a group was 75.4 kg. Later on, four students having weights, 72.9 kg, 73.8 kg, 79.5 kg and 87.4 kg joined the group. As a result, the average weight of all the students in the group increased by 0.24 kg. What was the number of students in the group, initially?

Ans
1. 36 ✗
2. 50 ✗
3. 46 ✓
4. 48 ✗

Question ID : **98958015638**
Status : **Not Answered**
Chosen Option : **--**

Q.24 In ΔABC, $BD \perp AC$. E is a point on BC such that $\angle BEA = x°$. If $\angle EAC = 38°$ and $\angle EBD = 40°$, then the value of x is:

Ans
1. 68° ✗
2. 78° ✗
3. 88° ✓
4. 72° ✗

Question ID : **98958015651**
Status : **Not Answered**
Chosen Option : **--**

Q.25

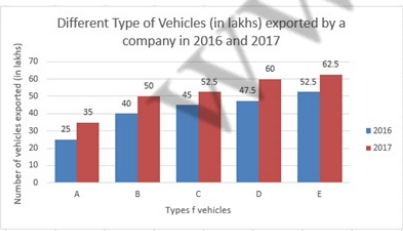

The given Bar Graph presents Different Type of Vehicles (in lakhs) exported by a company in 2016 and 2017.

The export of which type of vehicle in 2017 is approximately 18.3% more than the export of same type of vehicle in 2016?

Ans
1. C
2. B
3. E
4. D

Note: For this question, discrepancy is found in question/answer. Full Marks is being awarded to all candidates.

Question ID : **98958015658**

www.shikarat.com

Status : **Not Answered**
Chosen Option : **--**

Section : **English Language**

Q.1 Select the word which means the same as the group of words given

a rabbit's dwelling.

Ans
1. lair
2. sty
3. den
4. burrow ✔

Question ID : **98958015387**
Status : **Answered**
Chosen Option : **1**

Q.2 Select the most appropriate option to substitute the underlined segment in the given sentence. If there is no need to substitute it, select No improvement.

She has been writing this novel for a year but she did not finish it yet.

Ans
1. had not finished it
2. has not finished it ✔
3. No improvement
4. has not finish it

Question ID : **98958015371**
Status : **Answered**
Chosen Option : **2**

Q.3 Select the word which means the same as the group of words given.

A sound that cannot be heard

Ans
1. inevitable
2. incomprehensible
3. illegible
4. inaudible ✔

Question ID : **98958015388**
Status : **Answered**
Chosen Option : **2**

Q.4 Select the most appropriate antonym of the given word.

OPAQUE

Ans
1. clear ✔
2. frosty
3. dull
4. hazy

Question ID : **98958015383**
Status : **Answered**
Chosen Option : **1**

www.shikarat.com

Q.5 **Select the most appropriate option to substitute the underlined segment in the given sentence. If there is no need to substitute it, select No improvement.**

They dissuaded me <u>of visiting</u> the War Memorial but I really wanted to see it.

Ans

✗ 1. of visit

✓ 2. from visiting

✗ 3. No improvement

✗ 4. to visiting

Question ID : **98958015372**
Status : **Answered**
Chosen Option : **4**

Q.6 **Select the most appropriate word to fill in the blank.**

She was _____ to have worked with some renowned scientists of the world.

Ans

✗ 1. affluent

✗ 2. charmed

✓ 3. fortunate

✗ 4. favourable

Question ID : **98958015392**
Status : **Answered**
Chosen Option : **4**

Q.7 **Select the most appropriate word to fill in the blank.**

Adali Khal is such a _____ village in Garhwal that hardly any tourist can reach there.

Ans

✓ 1. remote

✗ 2. dreaming

✗ 3. lonesome

✗ 4. lost

Question ID : **98958015391**
Status : **Answered**
Chosen Option : **4**

Q.8 **In the sentence identify the segment which contains the grammatical error.**

The launch of the small electric car will depend to the willingness of buyers to pay more for it.

Ans

✗ 1. of buyers to pay more for it

✗ 2. The launch of the

✗ 3. small electric car will

✓ 4. depend to the willingness

Question ID : **98958015368**
Status : **Answered**
Chosen Option : **3**

Q.9 **Select the most appropriate meaning of the given idiom.**

www.shikarat.com

The crux of the matter

Ans
1. the lesser issue
2. the interesting thing
3. the critical point
4. the unknown point

Question ID : **98958015385**
Status : **Answered**
Chosen Option : **1**

Q.10 In the sentence identify the segment which contains the grammatical error.

The promoters of Med Hospitals has agreed to sell their business to Pal Hospitals.

Ans
1. Med Hospitals has agreed
2. to sell their business
3. to Pal Hospitals
4. The promoters of

Question ID : **98958015367**
Status : **Answered**
Chosen Option : **1**

Q.11 Select the correct indirect form of the given sentence.

Bhola said to his mother, "Why is this charcoal so black?"

Ans
1. Bhola told his mother why that charcoal was so black.
2. Bhola asked his mother why this charcoal is so black.
3. Bhola asked his mother why that charcoal was so black.
4. Bhola asked his mother why was that charcoal so black.

Question ID : **98958015370**
Status : **Answered**
Chosen Option : **2**

Q.12 Select the most appropriate synonym of the given word.

ENTHRALL

Ans
1. mesmerize
2. repel
3. disgust
4. free

Question ID : **98958015382**
Status : **Answered**
Chosen Option : **1**

Q.13 Select the most appropriate synonym of the given word.

FORTIFY

Ans
1. loosen
2. neglect

www.shikarat.com

✗ 3. harm

✓ 4. secure

Question ID : **98958015381**
Status : **Answered**
Chosen Option : **3**

Q.14 Select the wrongly spelt word.

Ans

✓ 1. behaive

✗ 2. better

✗ 3. board

✗ 4. bliss

Question ID : **98958015389**
Status : **Answered**
Chosen Option : **1**

Comprehension:

In the following passage some words have been deleted. Fill in the blanks with the help of the alternatives given. Select the most appropriate option for each blank.

China is the largest producer of pork, but it (1) _____ a big problem at the moment. There is an epidemic (2) _____ is killing its pigs. The virus was first (3) _____ in August last year, but one million pigs have died by now. It is a (4) _____ virus and when a pig catches it, it dies. China thinks that one third of (5) _____ pigs are going to die by the end of this year.

SubQuestion No : 15

Q.15 Select the most appropriate option for blank No. 1.

Ans

✓ 1. is facing

✗ 2. face

✗ 3. was facing

✗ 4. faced

Question ID : **98958015374**
Status : **Answered**
Chosen Option : **1**

Comprehension:

In the following passage some words have been deleted. Fill in the blanks with the help of the alternatives given. Select the most appropriate option for each blank.

China is the largest producer of pork, but it (1) _____ a big problem at the moment. There is an epidemic (2) _____ is killing its pigs. The virus was first (3) _____ in August last year, but one million pigs have died by now. It is a (4) _____ virus and when a pig catches it, it dies. China thinks that one third of (5) _____ pigs are going to die by the end of this year.

SubQuestion No : 16

Q.16 Select the most appropriate option for blank No. 2.

Ans

✗ 1. what

✗ 2. whom

✗ 3. who

✓ 4. which

Question ID : **98958015375**
Status : **Answered**

www.shikarat.com

Chosen Option : **1**

Comprehension:

In the following passage some words have been deleted. Fill in the blanks with the help of the alternatives given. Select the most appropriate option for each blank.

China is the largest producer of pork, but it (1) _____ a big problem at the moment. There is an epidemic (2) _____ is killing its pigs. The virus was first (3) _____ in August last year, but one million pigs have died by now. It is a (4) _____ virus and when a pig catches it, it dies. China thinks that one third of (5) _____ pigs are going to die by the end of this year.

SubQuestion No : 17

Q.17 Select the most appropriate option for blank No. 3.

Ans

✗ 1. invented

✓ 2. discovered

✗ 3. learned

✗ 4. searched

Question ID : **98958015376**
Status : **Answered**
Chosen Option : **2**

Comprehension:

In the following passage some words have been deleted. Fill in the blanks with the help of the alternatives given. Select the most appropriate option for each blank.

China is the largest producer of pork, but it (1) _____ a big problem at the moment. There is an epidemic (2) _____ is killing its pigs. The virus was first (3) _____ in August last year, but one million pigs have died by now. It is a (4) _____ virus and when a pig catches it, it dies. China thinks that one third of (5) _____ pigs are going to die by the end of this year.

SubQuestion No : 18

Q.18 Select the most appropriate option for blank No. 4.

Ans

✗ 1. violent

✗ 2. cruel

✗ 3. bloody

✓ 4. deadly

Question ID : **98958015377**
Status : **Answered**
Chosen Option : **4**

Comprehension:

In the following passage some words have been deleted. Fill in the blanks with the help of the alternatives given. Select the most appropriate option for each blank.

China is the largest producer of pork, but it (1) _____ a big problem at the moment. There is an epidemic (2) _____ is killing its pigs. The virus was first (3) _____ in August last year, but one million pigs have died by now. It is a (4) _____ virus and when a pig catches it, it dies. China thinks that one third of (5) _____ pigs are going to die by the end of this year.

SubQuestion No : 19

Q.19 Select the most appropriate option for blank No. 5.

Ans

✗ 1. theirs

✓ 2. its

✗ 3. hers

✗ 4. his

www.shikarat.com

Question ID : **98958015378**
Status : **Answered**
Chosen Option : **2**

Q.20 Select the correct passive form of the given sentence.

The merchant took out the dead parrot from the cage.

Ans
✗ 1. The dead parrot took out from the cage by the merchant.
✗ 2. The dead parrot was taking out from the cage by the merchant.
✗ 3. The dead parrot is taken out from the cage by the merchant.
✓ 4. The dead parrot was taken out from the cage by the merchant.

Question ID : **98958015369**
Status : **Answered**
Chosen Option : **4**

Q.21 Select the most appropriate meaning of the given idiom.

Four corners of the earth

Ans
✓ 1. from all parts of the world
✗ 2. from the very beginning
✗ 3. from morning till night
✗ 4. from beginning to end

Question ID : **98958015386**
Status : **Answered**
Chosen Option : **1**

Q.22 Given below are four jumbled sentences. Out of the given options pick the one that gives their correct order.

A. There was an old apple tree in the centre of a village.
B. The adults also sat in the shade and discussed important things.
C. They remembered that they too had played around the tree when they were young.
D. Children loved to play around the tree and pick delicious apples.

Ans
✗ 1. ACBD
✗ 2. DCAB
✗ 3. CBAD
✓ 4. ADBC

Question ID : **98958015379**
Status : **Answered**
Chosen Option : **4**

Q.23 Given below are four jumbled sentences. Out of the given options pick the one that gives their correct order.

A. But after a while they all began to blur in our memories.
B. When we arrived in Bangkok, we took a tour of the city's famous Buddhist temples.
C. However there was one temple, the Temple of Golden Buddha, which left an indelible impression in our hearts and minds.
D. We visited numerous temples that day.

Ans
✗ 1. DCBA
✗ 2. BACD

www.shikarat.com

3. ADBC

4. BDAC

Question ID : **98958015380**
Status : **Answered**
Chosen Option : **4**

Q.24 Select the wrongly spelt word.

Ans

1. influence

2. independence

3. inefficent

4. inequality

Question ID : **98958015390**
Status : **Answered**
Chosen Option : **2**

Q.25 Select the most appropriate antonym of the given word.

DENOUNCE

Ans

1. vilify

2. applaud

3. blame

4. criticise

Question ID : **98958015384**
Status : **Answered**
Chosen Option : **4**

www.shikarat.com